2+2=4 Fluency

The 5 and 10 times-tables

grammarsaurus.co.uk

1) Complete the number tracks below.

10			25	30			45	

0	10				50

Write the numbers that are in both the 5 and 10 times-tables.

_____

2)

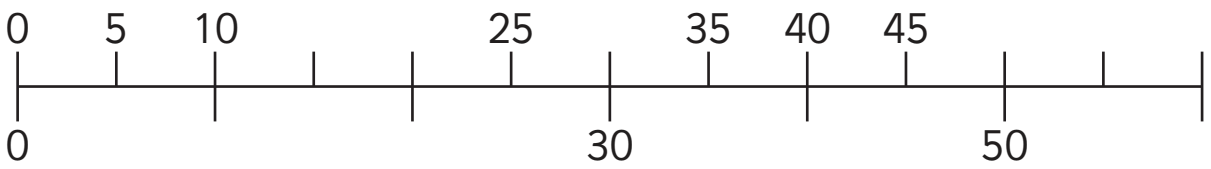

Complete the number line below.

Write the numbers that are in both the 5 and 10 times-tables.

_____

3) Complete the calculations below. Use counters to help you.

5 x 6 = 10 x ____

____ x 5 = 10 x 4

4 x 5 = ____ x 10

6 x 10 = 5 x ____